What time is it?/What's the time?

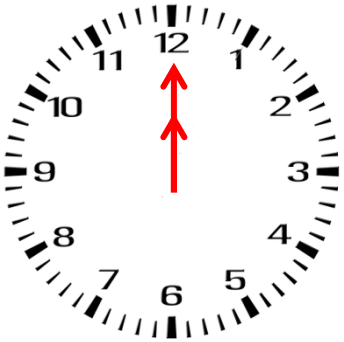

12:00 It's twelve o'clock

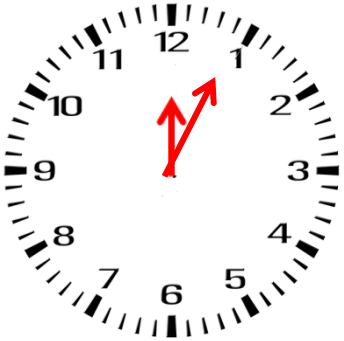

12:05 It's five past twelve

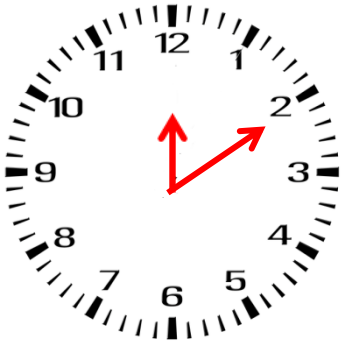

12:10 It's ten past twelve

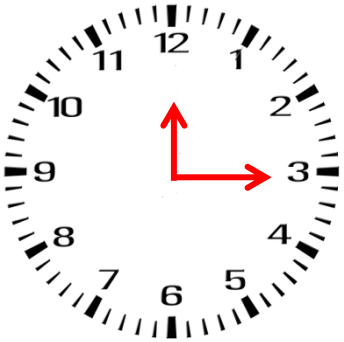

12:15 It's a quarter past twelve

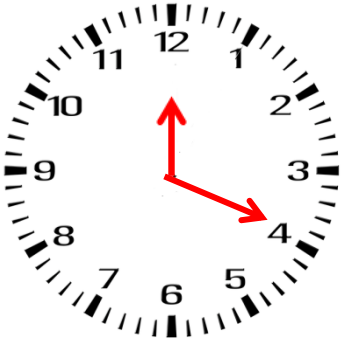

12:20 It's twenty past twelve

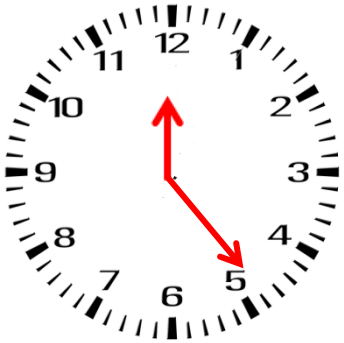

12:25 It's twenty-five past twelve

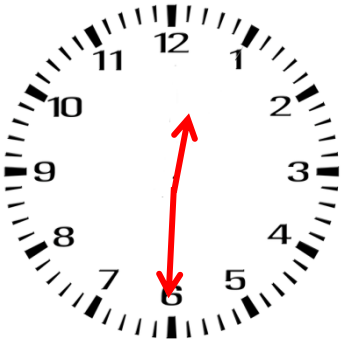

12:30 It's half past twelve

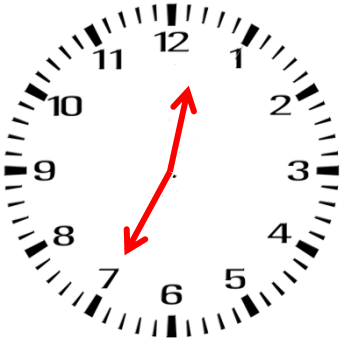

12:35 It's twenty-five to one

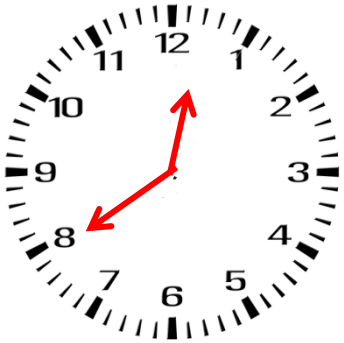

12:40 It's twenty to twelve

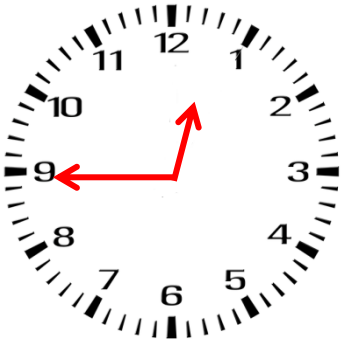

12:45 It's a quarter to one

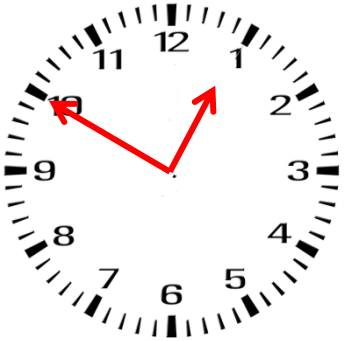

12:50 It's ten to one

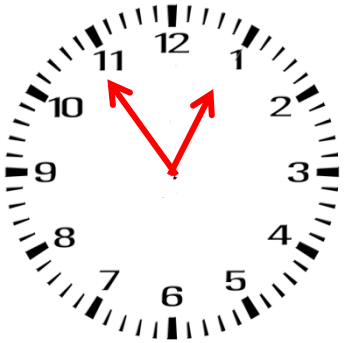

12:55 It's five to one